Additions - Castle - Example - 1a

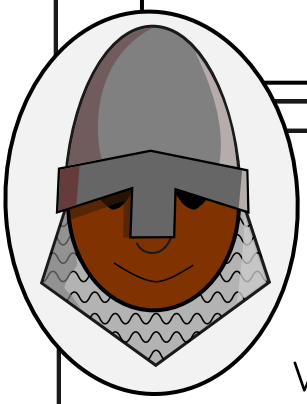

Draw your castle's extra parts.

Each part has a value.

When added together their total should equal -

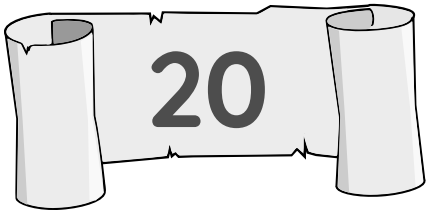

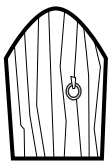

3

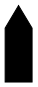

1

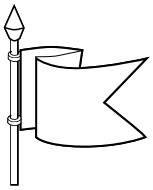

1

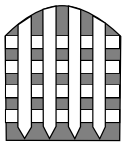

4

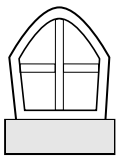

2

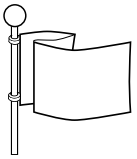

2

©wordpip